# Money Magic

## Count Your Coins

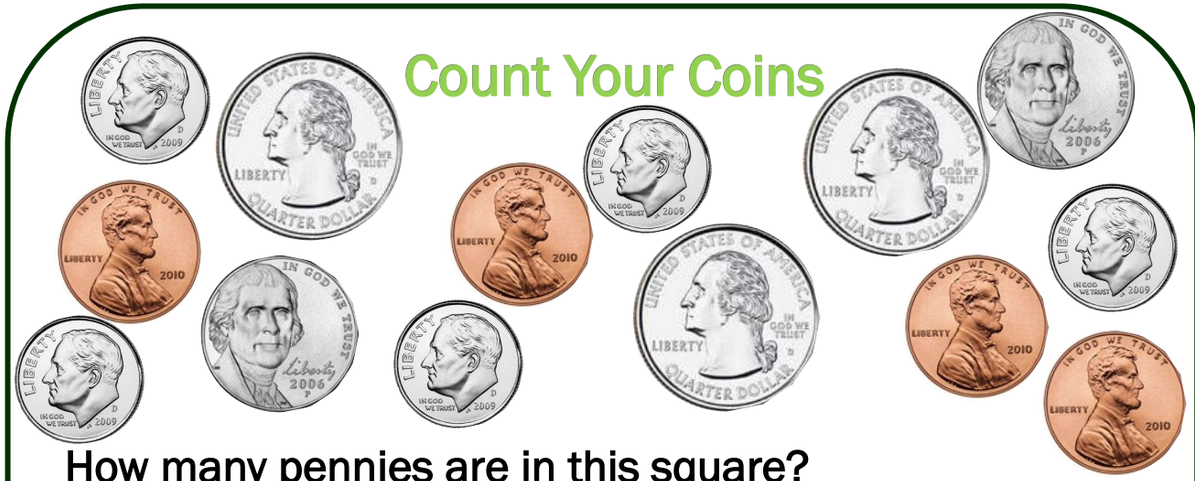

How many pennies are in this square? _____

How many nickels are in this square? _____

How many dimes are in this square? _____

How many quarters are in this square? _____

How many coins are in this square?_____

## Count the money in this square

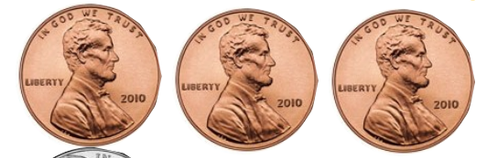

=_____¢

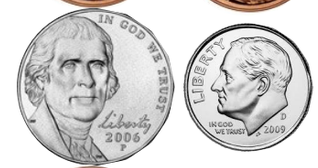

=_____¢

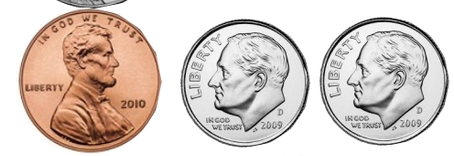

=_____¢

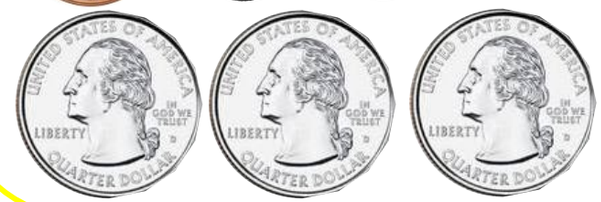

=_____¢

## Money Match Up

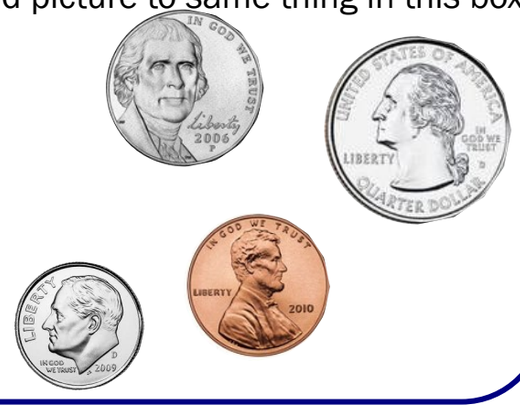

Draw lines to connect each word and picture to same thing in this box.

| | |
|---|---|
| 1¢ | Dime |
| 10¢ | Penny |
| 25¢ | Nickel |
| 5¢ | Quarter |

Get a coin and draw the front and back of it in the circles below, or use your imagination to draw a new coin.

Front

Back

I Drew a

_____

When you've done all the activities on the placemat, wipe it off and start over again!